Enlargements

L.5

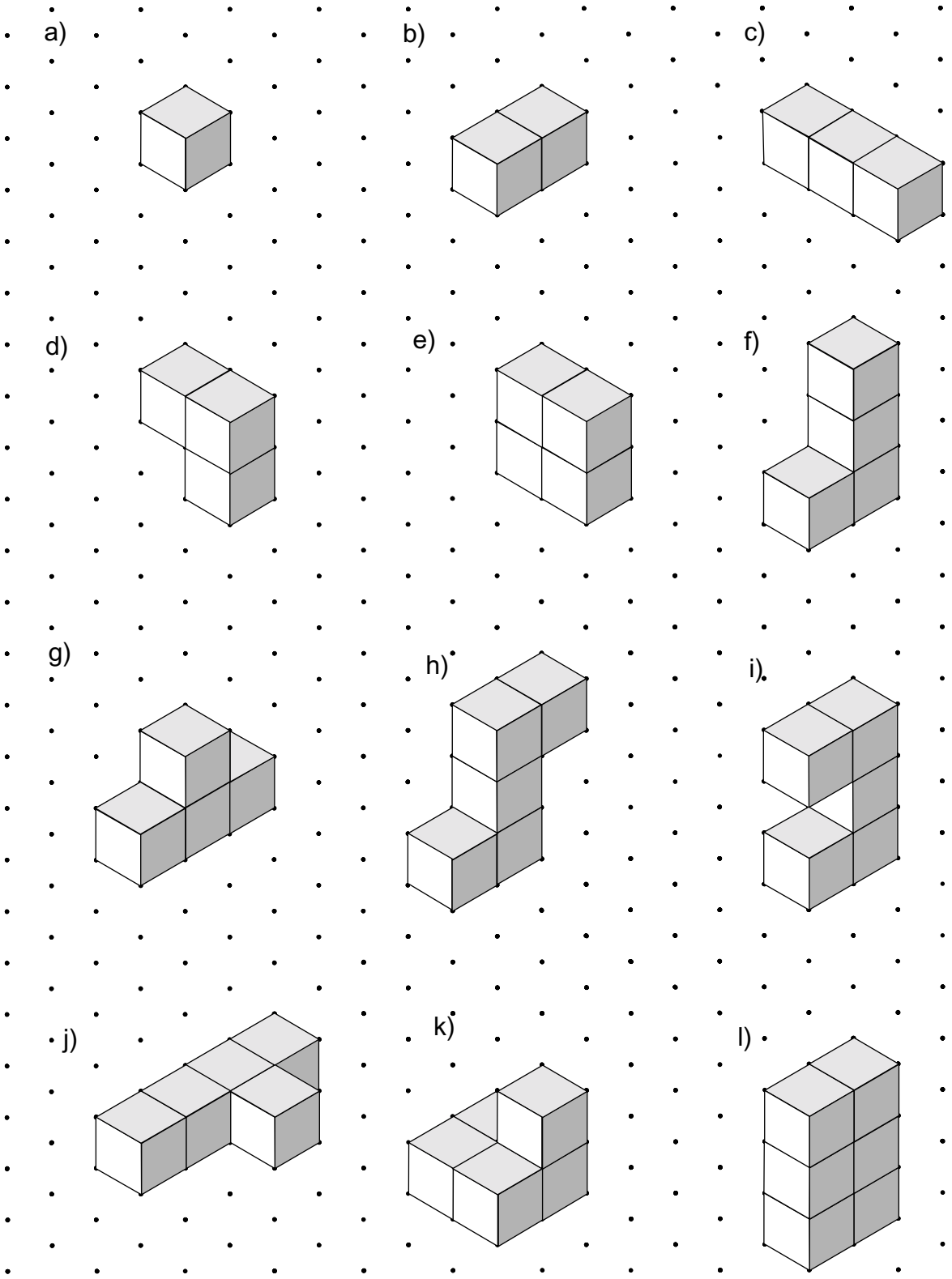

In each of the following, draw the shape enlarged. Make each diagram twice as high, twice as long and twice as wide as the original.