Angles in Circles
National 4

1.

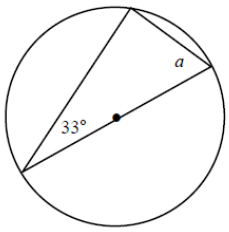

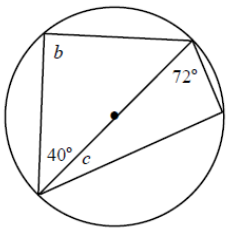

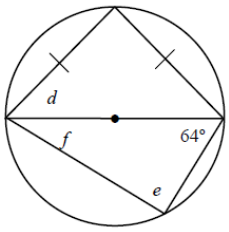

Calculate the size of each of the angles marked with letters in the diagrams below.

2.

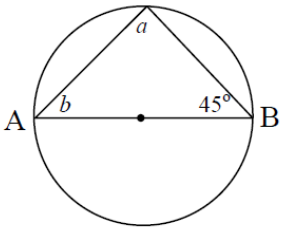

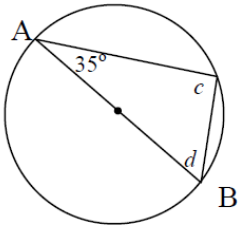

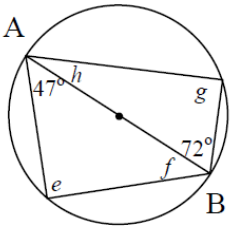

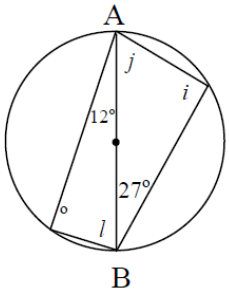

In each of the diagrams below AB is a diameter. Find the missing angles in each diagram.

3.

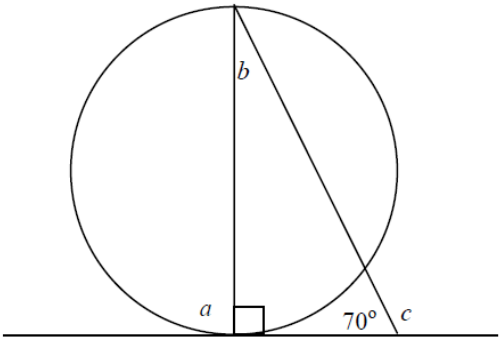

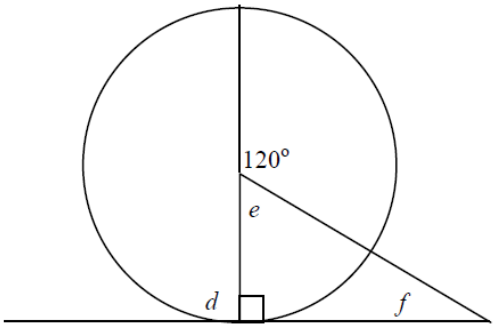

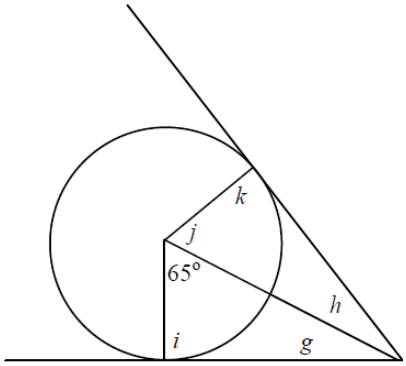

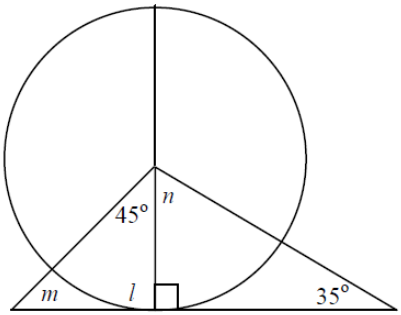

Calculate the sizes of the angles marked ***a***, ***b***, ...***n***, in the diagrams below.