Homework 10
Percentages (3)

Name:

Class:

Mark:

LOOK AT THE FOLLOWING EXAMPLE TO HELP YOU CONVERT A FRACTION TO A PERCENTAGE :-

To change $\frac{1}{2}$ to a percentage, type the following into your calculator:

1 ÷ 2 × 1 0 0 =

1. Use a calculator where necessary and change each fraction to a percentage :-

a $\frac{8}{25}$ **b** $\frac{12}{40}$ **c** $\frac{5}{8}$ **d** $\frac{11}{80}$

2. Andrew sat a Maths test which comprised of twenty questions each worth two marks.

Andrew scored 32 marks. Write his test score as a percentage.

HINT: Work out how many marks the test was worth in total first.

3. Patel scored $\frac{32}{50}$ for French, $\frac{45}{72}$ for Music, $\frac{18}{25}$ for English and $\frac{22}{30}$ for Maths.

Convert each of Patel's scores to percentages and list his scores in order from best to worst.

French: **Music:** **English:** **Maths:**