Homework 8
Percentages (1)

Name:

Class: Mark:

1. Find without a calculator :-

a 50% of £9

b 75% of 9600kg

c $33\frac{1}{3}$% of 360m

d 75% of £5

e $66\frac{2}{3}$% of 1.2kg

f 25% of 300p

2. Find using a calculator:-

a 80% of $90

b 60% of 240p

c 70% of 520cm

d 30% of 3100km

e 15% of 120g

f 8% of £66